For more materials visit www.educationobserver.com/forum

Part A General Intelligence and Reasoning

Directions (Q. Non. 1-4) Select the related letters / word / number from the given alternatives.

1. Tanning : Leather : : Pyrotechnics : ?
(a) Bombs (b) Fireworks
(c) Wool (d) Machinery

2. King : Throne : : Rider : ?
(a) Chair (b) Horse
(c) Seat (d) Saddle

3. F : 216 : : L : ?
(a) 1728 (b) 1700
(c) 1600 (d) 1723

4. MOUSE : KPSTC : : LIGHT : ?
(a) MGHFU (b) JGEFR
(c) JJEIR (d) MJHIU

5. If 264 * 2 = 6, 870 * 3 = 11, then what should 735 * 5 be?
(a) 12 (b) 16
(c) 03 (d) 05

6. Which one of the given responses would be a meaningful order of the following ?
1. Implementation
2. Conceptual Modelling
3. Requirements Analysis
4. Logical Modelling
5. Physical Model
6. Schema Refinement

(a) 3, 2, 4, 6, 5, 1
(b) 1, 3, 2, 6, 5, 4
(c) 3, 2, 5, 4, 6, 1
(d) 3, 2, 1, 4, 6, 5

Directions (Q. Non. 7-8) *Which one set of letters when sequentially placed at the gaps in the given letter series shall complete it ?*

7. b_ab_b_aab_b
(a) abbb (b) abba
(c) baaa (d) aabb

8. _bcab_cabc_abca_b
(a) abca (b) aabc
(c) bbca (d) abac

Directions (Q. Non. 9-13) *Find the odd word / number / number-pair from the given alternatives.*

9. (a) Head (b) Heed
(c) Led (d) Heap

10. (a) Scurvy
(b) Rickets
(c) Night-blindness
(d) Influenza

11. (a) Rain (b) Shower
(c) Sleet (d) Raisin

12. (a) 547-563 (b) 71-55
(c) 517-523 (d) 248-231

13. 10, 13, 234, 681, 997
(a) 10 (b) 234 (c) 13 (d) 681

Directions (Q. Non. 14-18) *a series is given, with one term missing. Choose the correct alternative from the given ones that will complete the series.*

14. AFI, JOR, MRU, ?
(a) GJN (b) HMP (c) PMO (d) RJL

15. bc, cde, de, efg, fg, ?
(a) ghi (b) fgh (c) hij (d) ijk

16. C - 3, E - 5, G - 7, I - 9, ?,
(a) X - 24, M - 21
(b) K - 11, M - 13
(c) O - 15, X - 24
(d) M - 18, K - 14

17. 5, 16, 51, 158, ?
(a) 1452 (b) 483 (c) 481 (d) 1454

18. 9 * 2 : 9 * 9 : : 9 * 5 : ?
(a) 9 × 4 (b) 9 × 6
(c) 9 × 7 (d) 9 × 8

19. Priti scored more than Rahul. Yamuna scored as much as Divya. Lokita scored less than Manju. Rahul scored more than Yamuna. Manju scored less than Divya. Who scored the lowest?
(a) Manju (b) Yamuna
(c) Lokita (d) Rahul

For more materials visit www.educationobserver.com/forum

20. A man showed a boy next to him and said "He is the son of my wife's sister-in-law but I am the only child of my parents." How is my son related to him?

(a) Cousin (b) Brother
(c) Uncle (d) Nephew

21. Find the correct group of signs to solve the equation.

24 * 16 * 8 * 32

(a) ÷ − = (b) − + =
(c) × ÷ = (d) + − =

22. Sunil is the son of Kesav. Simran, Kesav's sister, has a son Maruti and daughter Sita. Prem is the maternal uncle of Maruti. How is Sunil related to Maruti?

(a) Cousin (b) Uncle
(c) Brother (d) Nephew

Directions (Q. Non. 23-25) From the given alternatives, select the word which cannot be formed using the letters of the given word.

23. MANUSCRIPT

(a) PRIMUS (b) SMART
(c) RUSTIC (d) MASTER

24. SEGREGATION

(a) NATION
(b) GREAT
(c) GREETINGS
(d) SEATING

25. CONSTITUTIONAL

(a) TUITION (b) TALENT
(c) LOCATION (d) CONSULT

26. If each of the letters in the English alphabet is assigned an even numerical value by giving A = 2, B = 4 and so on, what would be the total value of the letters for the word 'LADY' when similarly coded?

(a) 74 (b) 72 (c) 84 (d) 82

27. If the word 'LEADER' is coded as 20-13-9-12-13-26, how would you write 'LIGHT'?

(a) 20-16-17-15-27
(b) 20-15-16-18-23
(c) 20-17-15-16-28
(d) 20-16-15-17-22

28. If the first and second letters in the word 'COMMUNICATIONS' were interchanged, also the third and the fourth letters, the fifth and sixth letters and so on, which letter would be the tenth letter counting from your right?

(a) U (b) A
(c) T (d) N

29. Which of the following interchanges of numbers would make the given equation correct?

$8 \times 20 \div 3 + 9 - 5 = 38$

(a) 3, 8 (b) 8, 9
(c) 3, 5 (d) 3, 9

30. Put the correct mathematical signs in the following equation from the given alternatives.

33 ? 11 ? 3 ? 6 = 115

(a) +, −, × (b) ×, ÷, −
(c) ÷, ×, × (d) −, ×, +

31. Select the correct combination of mathematical signs to replace * signs and to balance the given equation.

15 * 24 * 3 * 6 * 17

(a) + ÷ − = (b) + × = ÷
(c) − × = + (d) − ÷ + =

Directions (Q. Non. 32-34) *Select the missing number from the given responses.*

32.

84	81	88
14 12	18 9	? 11

(a) 10 (b) 12
(c) 14 (d) 16

33.

3	5	8	7
4	6	4	6
5	2	2	3
58	58	62	?

(a) 126 (b) 122 (c) 128 (d) 124

34.

4	3	2
6	9	10
9	27	?

(a) 30 (b) 20 (c) 50 (d) 54

35. Raj is standing in the middle of a square field. He starts walking diagonally to North-East. Then, he turns right and reaches the far end of the field. Then, he turns right and starts walking. In the midway, he again turns right and starts walking. In halfway, he turns to his left and reaches a new far end. In what direction is Raj now?

(a) North (b) South
(c) North-West (d) South-West

36. A boy starts from home in early morning and walks straight for 8 km facing the Sun. Then, he takes a right turn and walks for 3 km. Then, he turns right again and walks for 2 km and then turns left and walks for 1 km. Then, he turns right, travels 1 km and then turns right and travels for 4 km straight. How far is he from the starting point?

(a) 5 km (b) 6 km
(c) 2 km (d) 4km

Directions (Q. Non. 37-38) *One I two statements are. given, followed by two / three conclusions I, II and HI. You have to consider the statements to be true even if they seem to be at variance from commonly known facts. You have to decide which of the given conclusions, if any, follow from the given statements.*

37. Statement Sick people need medicine.

Conclusions

I. Healthy people do not need medicine.
II. People keep medicine in their home.

(a) Only Conclusion I follows
(b) Only Conclusion II follows
(c) Both Conclusions I and II follow
(d) Neither Conclusion I nor II follows

38. Statements

I. Some years are decades.
II. All centuries are decades.

Conclusions

I. Some centuries are years.
II. Some decades are years.
III. No century is a year.

(a) Conclusions I and II follow
(b) Conclusions I and III follow
(c) Only conclusion I follows
(d) Only conclusion II follows

39. there is a ball and a rectangular jar. Four positions are shown below to keep then balanced. Which of the following will not ge balanced easily?

Question figures

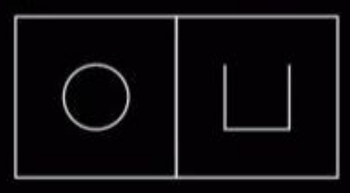

Answer figures

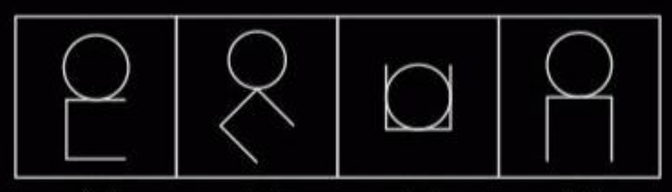

(a) (b) (c) (d)

40. Which one of the four boxes given below is created by folding the given key design in the question figure?

For more materials visit www.educationobserver.com/forum

Question figure

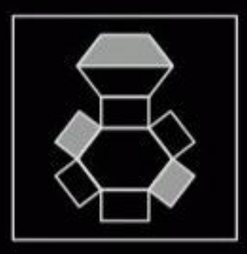

Answer figures

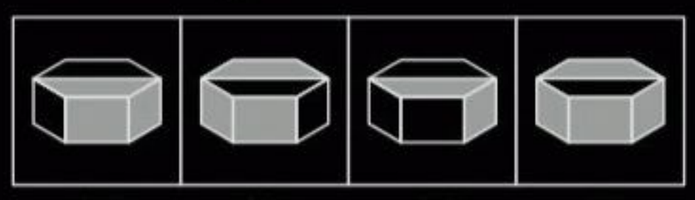

(a) (b) (c) (d)

41.

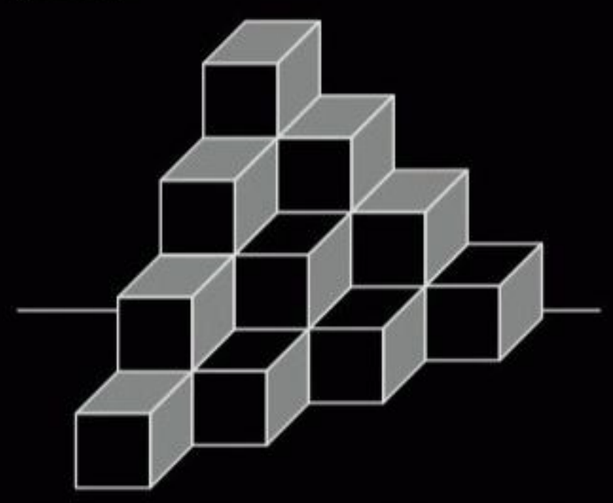

How many cubes are there in the group ?

(a) 10 (b) 16 (c) 18 (d) 20

42.

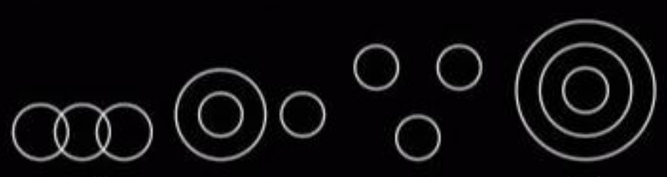

Which one of the following diagrams best depicts the relationship among Earth, Sea and, Sun ?

Question figure

(a) (b) (c) (d)

Answer figures

43.

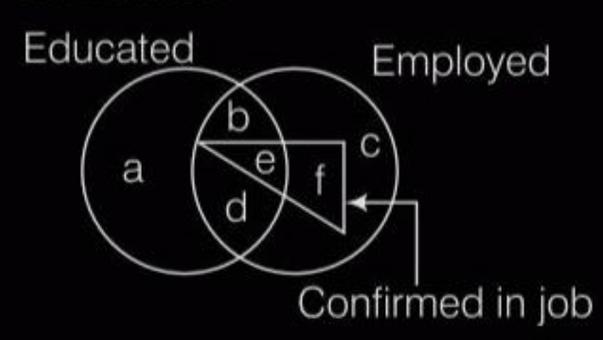

Read the figure and find the region representing persons who are educated and employed but not confirmed.

(a) ac (b) abc (c) bd (d) adc

44.

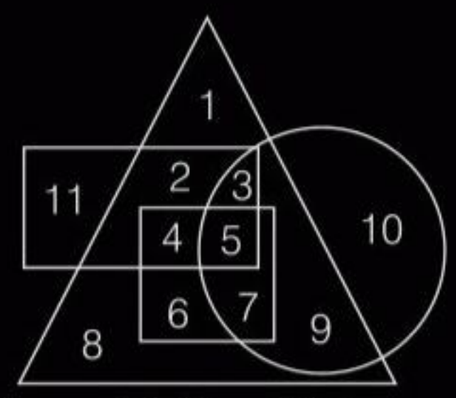

In the given diagram, circle represents professionals, square represents dancers, triangle represents musicians and rectangle represents Europeans. Different regions in the diagram are numbered 1 to 11. Who among the following is neither a dancer nor a musician but is professional and not a European ?

(a) 8 (b) 11 (c) 1 (d) 10

Directions (Q. Non. 45-46) In these question which answer figure will complete the pattern in the question figure?

45. Question figure

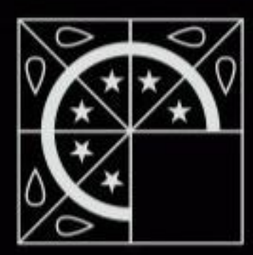

Answer figures

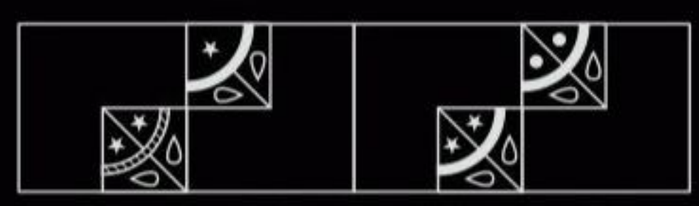

(a) (b) (c) (d)

46. Question figure

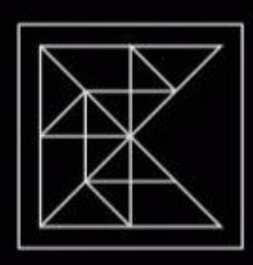

Answer figures

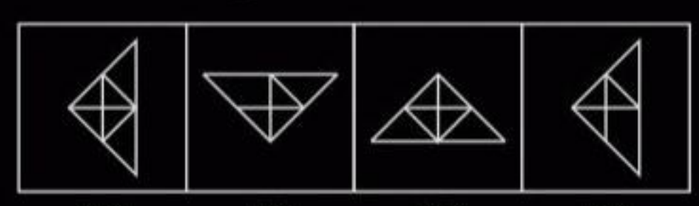

(a) (b) (c) (d)

47. Which of the answer figures includes the separate components found in the question figure?

Question figures

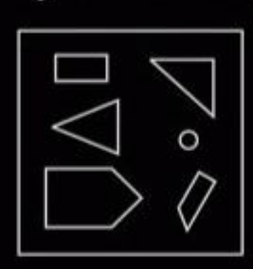

Answer figures

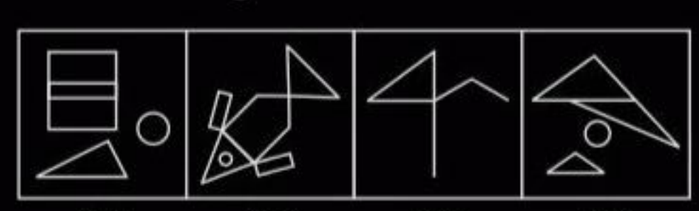

(a) (b) (c) (d)

48. A piece of paper is folded and punched as shown below in the question figures. From the given answer figures, indicate how it will appear when opened.

Question figures

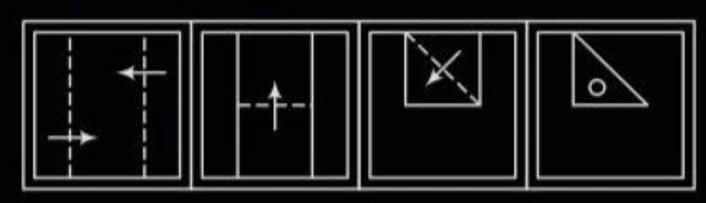

Answer figures

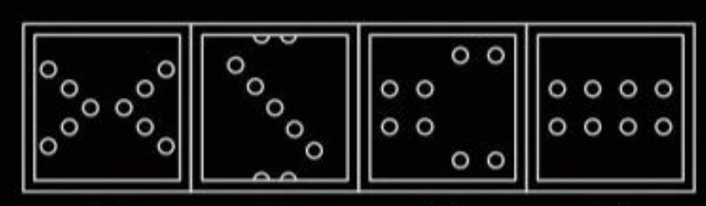

(a) (b) (c) (d)

49. Choose the right water image of the question figure from the given answer figures.

Question figure

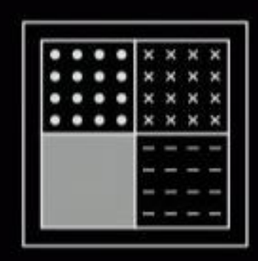

Answer figures

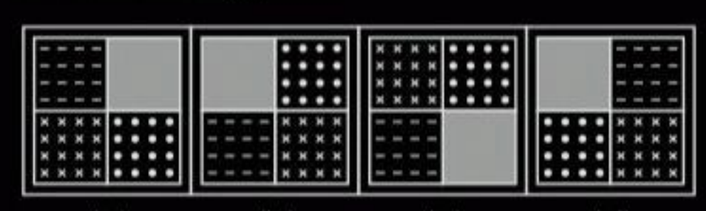

(a) (b) (c) (d)

50. A word is represented by only one set of numbers as given in any one of the alternatives. The sets of numbers given in the alternatives are represented by two classes of alphabets as in two matrices given below. The columns and rows of Matrix I are numbered from 0 to 4 and that of Matrix II are numbered from 5 to 9. A letter from these matrices can be represented first by its row and next by its column, *e.g.*, 'D' can be represented by 02, 14, etc., and 'R' can be represented by 57, 76, etc. Similarly, you have to identify the set for the word 'BEST'.

Matrix-I

	0	1	2	3	4
0	B	C	D	E	F
1	E	F	B	C	D
2	C	D	E	F	B
3	F	B	C	D	E
4	D	E	F	B	C

Matrix-II

	5	6	7	8	9
5	P	Q	R	S	T
6	S	T	P	Q	R
7	Q	R	S	T	P
8	T	P	Q	R	S
9	R	S	T	P	Q

(a) 24, 22, 76, 97
(b) 24, 21, 77, 97
(c) 24, 22, 77, 97
(d) 24, 22, 77, 96

For more materials visit www.educationobserver.com/forum

PART B : General Awareness

51. Social accounting system in India classified into is
(a) enterprise, households and government
(b) assets, liabilities and debt position
(c) public sector, private sector and joint sector
(d) income, product and expenditure

52. Forced savings refer to
(a) taxes on individual income and wealth
(b) compulsory deposits imposed on income tax payers
(c) provident fund contribution of private sector employees
(d) reduction of consumption consequent to a rise in prices

53. The demand for labour is called
(a) direct demand
(b) derived demand
(c) factory demand
(d) market demand

54. Which of the following is not an investment expenditure in goods and services?
(a) Purchase of a house
(b) Purchase of a machinery
(c) An increase in business inventories
(d) Expansion of the main plant of a company

55. Which one of the following represents the savings of the private corporate sector?
(a) Total profits of a company
(b) Undistributed profits
(c) Excess of income over expenditure
(d) Dividends paid to shareholders

56. Who presides over the joint session of Indian Parliament?
(a) President of India
(b) Chairperson of Rajya Sabha
(c) Senior most Member of Parliament
(d) Speaker of Lok Sabha

57. Division of powers and independent Judiciary are the two important features of
(a) unitary form of Government
(b) democratic form of Government
(c) federal form of Government
(d) socialist form of Government

58. Which article of the Indian Constitution did Dr BR Ambedkar term as the 'Heart and Soul of the Indian Constitution'?
(a) Article 19 (b) Article 356
(c) Article 32 (d) Article 14

59. Who was the first to use the term 'State'?
(a) Plato (b) Aristotle
(c) Machiavelli (d) Hobbes

60. Under which article of the Constitution of India, can the fundamental rights of the members of the Armed Forces be specifically restricted?
(a) Article 19 (b) Article 21
(c) Article 25 (d) Article 33

61. Pulakesin II was the greatest ruler of the
(a) Chalukyas of Badami
(b) Chalukyas of Kalyani
(c) Pallavas of Kanchi
(d) Cholas of Tamil Nadu

62. The Uttaramerur inscription provides information on the administration of the
(a) Satavahanas
(b) Pallavas
(c) Cholas
(d) Chalukyas

63. Pitts India Act of 1784 was a/an
(a) regulating act (b) ordinance
(c) resolution (d) white paper

64. Which one of the following statements is not true in respect of AO Hume ?
(a) He was a member of the Indian Civil Service
(b) He founded the Indian National Congress
(c) He presided over the Congress Annual Sessions twice
(d) He was an ornithologist

65. Which of the following movements saw the biggest peasant guerilla war on the eve of independence?
(a) Tebhaga Movement
(b) Punnapra Vayalar Movement
(c) Telangana Movement
(d) Noakhali Movement

66. Maps on large scale, representing both natural and man-made features are called
(a) Topographic maps
(b) Thematic maps
(c) Atlas maps
(d) Wall maps

67. Which river in India flows in a rift-valley?
(a) Tapti (b) Narmada
(c) Krishna (d) Cauvery

68. A narrow strip of land that connects two larger land masses is called
(a) peninsula (b) cape
(c) isthmus (d) strait

69. Tiny marine animals which constitute limestone skeletons are called
(a) foraminifera (b) coral reefs
(c) diatoms (d) clamitomonous

70. Apatanis are the major tribal group of
(a) Nagaland
(b) Sikkim
(c) Arunachal Pradesh
(d) Jharkhand

71. Which of the following plant pigments absorbs in red and far-red region of light?
(a) Chlorophyll
(b) Phytochrome
(c) Cryptochrome
(d) Carotenoids

72. The process through which excess of light energy is dissipated in photosynthesis is known as
(a) scavenging
(b) photolysis
(c) photophosphorylation
(d) quenching

73. AIDS virus destroys
(a) monocytes (b) neutrophils
(c) basophils (d) lymphocytes

74. Teeth and Bones acquire strength and rigidity from
(a) fluorine (b) chlorine
(c) sodium (d) calcium

75. The type of tail found in Shark is
(a) homocercal (b) heterocercal
(c) diphycercal (d) protocercal

76. The Sigmoid Colon is part of
(a) anal Canal (b) large Intestine
(c) ileum (d) small Intestine

77. A good conductor while carrying current is
(a) negatively charged
(b) positively charged
(c) electrically neutral
(d) alternately charged positive and negative

78. The angle between the magnetic meridian and the geographical meridian at a place is
(a) dip (b) declination
(c) latitude (d) azimuth

For more materials visit www.educationobserver.com/forum

79. The device used for measuring the wavelength of X-rays is
(a) cyclotron
(b) bragg spectrometer
(c) mass spectrometer
(d) GM counter

80. Alpha particle is the nucleus of an atom of
(a) hydrogen (b) helium
(c) oxygen (d) lthium

81. Who is the founder of 'Facebook' which is currently the No. 1 social networking website in India?
(a) Martin Cooper
(b) Orkut Buyukkokten
(c) Mark Zuckerberg
(d) Bill Gates

82. In programming, repeating some statements is usually called
(a) structure
(b) looping
(c) control structure
(d) compiling

83. Silicon is a polymer of
(a) silicon tetrachloride
(b) dialkyl dichloro silane
(c) silane
(d) tetraalkyl silane

84. Which is a natural colloid?
(a) Urea (b) Cane-sugar
(c) Blood (d) Sodium chloride

85. Which one of the following does not contain silver?
(a) Lunar caustic (b) German silver
(c) Horn silver (d) Ruby silver

86. The presence of cobalt in vitamin B_{12} was established for the first time by
(a) spectroscopy
(b) borax-Bead test
(c) sodium nitroprusside test
(d) hydrolysis test

87. Which bacterial strain developed from natural isolates by genetic manipulations can be used for treating oil spills?
(a) Agrobacterium
(b) Clostridium
(c) Nitrosomonas
(d) Pseudomonas

88. Coating of solid waste with impervious material is known as
(a) chemical fixation
(b) landfill
(c) capping
(d) encapsulation

89. Ultraviolet rays can be used in water treatment as
(a) precipitator (b) hydrolyser
(c) disinfectant (d) flocculator

90. Thiamidine dimer formation in DNA is caused by
(a) X-rays (b) β and γ-rays
(c) UV-rays (d) IR-rays

91. Winner of the Australian Open Men's Singles Title in 2013 is
(a) Andy Murray
(b) Roger Federer
(c) Novak Djokovic
(d) David Ferrer

92. Who among the following Presidents of MCC was a non-professional cricketer ?
(a) Colin Cowdrey
(b) Peter May
(c) Christopher Martin Jenkins
(d) Ted Dexter

93. Who won the Nobel Prize for Peace in 2012?
(a) UN Intergovernmental Panel on Climate Change
(b) International Atomic Energy Agency
(c) Liu Xiaobo
(d) European Union

94. Who won the Jnanpith Award for 2011?
(a) Sitakant Mahapatra
(b) Sachidananda Routray
(c) Pratibha Ray
(d) Gopinath Mohanty

95. Who is the author of the book "No Full Stops in India"?
(a) Ved Mehta
(b) Nirad C Choudhuri
(c) Mark Tully
(d) RK Narayan

96. Which one of the following pairs is wrongly matched?
(a) Red Square — Moscow
(b) Tiananmen Square — Beijing
(c) Tahrir Square — Abu Dhabi
(d) Trafalgar Square — London

97. The term of a non-permanent member of the UN Security Council is
(a) 6 months (b) 1 yr
(c) 2 yr (d) 3 yr

98. Who is the Chairman of the 20th Law Commission?
(a) Justice JS Verma
(b) Justice KG Balakrishnan
(c) Justice DK Jain
(d) Justice Usha Mehra

99. Julia Gillard is the Prime Minister of
(a) Belgium (b) Canada
(c) Australia (d) New Zealand

100. Which is the first state in India to pass the Food Security Law ?
(a) Kerala (b) Chhattisgarh
(c) Gujarat (d) Punjab

PART C : QUANTITATIVE APTITUDE

101. A and B together can complete a piece of work in 12 days, B and C can do it in 20 days and C and A can do it in 15 days. A, B and C together can complete it in
(a) 6 days (b) 8 days
(c) 10 days (d) 12 days

102. A and B together can complete a work in 3 days. They start together but, after 2 days, B left the work. If the work is completed after 2 more days, B alone could do the work in
(a) 4 days (b) 6 days
(c) 8 days (d) 10 days

103. A does 20% less work than B. If A can complete a piece of work in $7\frac{1}{2}$ h, then B can do it in
(a) 4 h (b) 6 h (c) 8 h (d) 10 h

104. A rational number between 3/4 and 3/8 is
(a) 7/3 (b) 16/9 (c) 9/16 (d) 1/7

105. Product of two coprime numbers is 117. Then their LCM is
(a) 9 (b) 13 (c) 39 (d) 117

106. The diameters of two circles are the side of a square and the diagonal of the square. The ratio of the areas of the smaller circle and the larger circle is
(a) 1 : 4 (b) $\sqrt{2} : \sqrt{3}$
(c) $1 : \sqrt{2}$ (d) 1 : 2

107. The total surface area of a sphere is 8π square unit. The volume of the sphere is
(a) $8/3\ \pi$ cubic unit
(b) $8\sqrt{3}\ \pi$ cubic unit
(c) $\frac{8\sqrt{3}}{5}\ \pi$ cubic unit
(d) $\frac{8\sqrt{2}}{3}\ \pi$ cubic unit

For more materials visit www.educationobserver.com/forum

108. A conical flask is full of water. The flask has base radius r and height h. This water is poured into a cylindrical flask of base radius mr. The height of water in the cylindrical flask is

(a) $\frac{h}{2}m^2$ (b) $\frac{2h}{m}$
(c) $\frac{h}{3m^2}$ (d) $\frac{m}{2h}$

109. A dozen pairs of socks quoted at ₹ 180 are available at discount of 20%. How many pairs of socks can be bought for ₹ 48?

(a) 4 pairs (b) 2 pairs
(c) 5 pairs (d) 3 pairs

110. The marked price of a table is ₹ 12000. If it was sold for ₹ 10500 after allowing a certain discount, then the rate of discount is

(a) 10% (b) 12.5%
(c) 15% (d) 17.5%

111. The marked price of a radio set is ₹ 480. The shopkeeper allows a discount of 10% and gains 8%. If no discount is allowed, his gain per cent would be

(a) 18% (b) 18.5%
(c) 20% (d) 25%

112. The prices of a school bag and a shoe are in the ratio 7 : 5. The price of a school bag is ₹ 200 more than the price of a shoe. Then, the price of a shoe is

(a) ₹ 700 (b) ₹ 500
(c) ₹ 1200 (d) ₹ 200

113. A sum of ₹ 300 is divided among P, Q and R in such a way that Q gets ₹ 30 more than P and R gets ₹ 60 more than Q. The ratio of their shares is

(a) 2 : 3 : 5 (b) 3 : 2 : 5
(c) 2 : 5 : 3 (d) 5 : 3 : 2

114. The average of nine numbers is 50. The average of the first five numbers is 54 and that of the last three numbers is 52. Then, the sixth number is

(a) 34 (b) 24
(c) 44 (d) 30

115. The average of the first nine integral multiples of 3 is

(a) 12 (b) 15
(c) 18 (d) 21

116. An article is sold for ₹ 300 at a profit of 20%. Had it been sold for ₹ 235, the loss percentage would have been

(a) 3 (b) 5
(c) 6 (d) 16

117. A box has 100 blue balls, 50 red balls and 50 black balls. 25% of blne balls and 50% of red balls are taken away. Then, percentage of black balls at present is

(a) 25% (b) $33\frac{1}{3}$%
(c) 40% (d) 50%

118. Two cars are moving with speeds v_1 and v_2 towards a crossing along two roads. If their distances from the crossing be 40 m and 50 m at an instant of time, then they do not collide, if their speeds are such that

(a) $v_1 : v_2 \neq 4 : 5$
(b) $v_1 : v_2 \neq 5 : 4$
(c) $v_1 : v_2 = 25 : 16$
(d) $v_1 : v_2 = 16 : 25$

119. A certain distance is covered at a certain speed. If half of this distance is covered in double the time, the ratio of the two speeds is

(a) 4 : 1 (b) 1 : 4
(c) 2 : 1 (d) 1 : 2

120. The simple interest on ₹ 4000 in 3 yr at the rate of x% per annum equals to the simple interest on ₹ 5000 at the rate of 12% per annum in 2 years. The value of x is

(a) 6% (b) 8% (c) 9% (d) 10%

121. If $x^2 - 3x + 1 = 0$, then the value of $x^2 + x + \frac{1}{x} + \frac{1}{x^2}$ is

(a) 2 (b) 6 (c) 8 (d) 10

122. If $\frac{4x-3}{x} + \frac{4y-3}{y} + \frac{4z-3}{z} = 0$, then the value of $\frac{1}{x} + \frac{1}{y} + \frac{1}{z}$ is

(a) 3 (b) 4 (c) 6 (d) 9

123. Find the simplest value of $2\sqrt{50} + \sqrt{18} - \sqrt{72}$ (given $\sqrt{2} = 1.414$).

(a) 9.898 (b) 10.312
(c) 8.484 (d) 4.242

124. If $a^2 + b^2 + 4c^2 = 2(a + b - 2c) - 3$ and a, b, c are real, then the value of $(a^2 + b^2 + c^2)$ is

(a) $3\frac{1}{4}$ (b) 2
(c) $2\frac{1}{4}$ (d) 3

125. A number x when divided by 289 leaves 18 as the remainder. The same number when divided by 17 leaves y as a remainder. The .value of y is

(a) 2 (b) 3 (c) 1 (d) 5

126. An equation of the form $ax + by + c = 0$ where, $a \neq 0, b \neq 0$ and $c = 0$ represents a straight line which passes through

(a) (2, 4) (b) (0, 0)
(c) (3, 2) (d) None of these

127. The numerator of a fraction is 4 less than its denominator. If the numerator is decreased by 2 and the denominator is increased by 1, then the denominator becomes eight times the numerator. Find the fraction.

(a) $\frac{3}{7}$ (b) $\frac{4}{8}$ (c) $\frac{2}{7}$ (d) $\frac{3}{8}$

128. If $x^2 = y + z, y^2 = z + x$ and $z^2 = x + y$, then the value of $\frac{1}{1+x} + \frac{1}{1+y} + \frac{1}{1+z}$ is

(a) 1 (b) 2 (c) 0 (d) –1

129. In a ΔABC, $\angle A = 90°$, $\angle C = 55°$, $\overline{AD} \perp \overline{BC}$. What is the value of $\angle BAD$?

(a) 60° (b) 45° (c) 55° (d) 35°

130. If G is the centroid of ΔABC and $\Delta ABC = 48\ cm^2$, then the area of ΔBGC is

(a) 8 cm^2 (b) 16 cm^2
(c) 24 cm^2 (d) 32 cm^2

131. The diagonals AC and BD of a cyclic quadrilateral $ABCD$ intersect each other at the point P. Then, it is always true that

(a) $AP \cdot CP = BP \cdot DP$
(b) $AP \cdot BP = CP \cdot DP$
(c) $AP \cdot CD = AB \cdot CP$
(d) $BP \cdot AB = CD \cdot CP$

132. N is the foot of the perpendicular from a point P of a circle with radius 7 cm, on a diameter AB of the circle. If the length of the chord PB is 12 cm, the distance of the point N from the point B is

(a) $12\frac{2}{7}$ cm (b) $3\frac{5}{7}$ cm
(c) $10\frac{2}{7}$ cm (d) $6\frac{5}{7}$ cm

133. If O be the circumcentre of a ΔPQR and $\angle QOR = 110°$, $\angle OPR = 25°$, then the measure of $\angle PRQ$ is

(a) 50° (b) 55° (c) 60° (d) 65°

134. A vertical stick 12 cm long casts a shadow 8 cm long on the ground. At the same time, a tower casts a shadow* 40 m long on the ground. The height of the tower is

(a) 60 m (b) 65 m
(c) 70 m (d) 72 m

For more materials visit www.educationobserver.com/forum

135. A, B, C, D are four points on a circle. AC and BD intersect at a point E such that $\angle BEC = 130°$ and $\angle ECD = 20°$. Then, $\angle BAC$ is
(a) 90° (b) 100° (c) 110° (d) 120°

136. In a triangle, if three altitudes are equal, then the triangle is
(a) equilateral (b) right
(c) isosceles (d) obtuse

137. The tops of two poles of height 24 m and 36 m are connected by a wire. If the wire makes an angle of 60° with the horizontal, then the length of the wire is
(a) $8\sqrt{3}$ m (b) 8 m
(c) $6\sqrt{3}$ m (d) 6 m

138. The value of $\frac{1}{\operatorname{cosec}\theta - \cot\theta} - \frac{1}{\sin\theta}$ is
(a) $\cot\theta$ (b) $\operatorname{cosec}\theta$
(c) $\tan\theta$ (d) 1

139. If $\cos\theta + \sin\theta = \sqrt{2}\cos\theta$, then $\cos\theta - \sin\theta$ is
(a) $-\sqrt{2}\cos\theta$ (b) $-\sqrt{2}\sin\theta$
(c) $\sqrt{2}\sin\theta$ (d) $\sqrt{2}\tan\theta$

140. If $\tan\alpha = n\tan\beta$ and $\sin\alpha$ Q $= m\sin\beta$, then $\cos^2\alpha$ is
(a) $\frac{m^2}{n^2}$ b) $\frac{m^2-1}{n^2-1}$
(c) $\frac{m^2+1}{n^2+1}$ (d) $\frac{m^2}{n^2+1}$

141. If $\cos^4\theta - \sin^4\theta = \frac{2}{3}$, then the value of $1 - 2\sin^2\theta$ is
(a) 0 (b) $\frac{2}{3}$
(c) $\frac{1}{3}$ (d) $\frac{4}{3}$

142. If $\tan\theta = \frac{3}{4}$ and θ is acute, then $\operatorname{cosec}\theta$ is equal to
(a) $\frac{5}{3}$ (b) $\frac{5}{4}$ (c) $\frac{4}{3}$ (d) $\frac{4}{5}$

143. The value of $\frac{1}{(1+\tan^2\theta)} + \frac{1}{(1+\cot^2\theta)}$ is
(a) 1 (b) 2 (c) $\frac{1}{2}$ (d) $\frac{1}{4}$

Directions (Q. Nos. 144-146) *Shown below is the multiple bar diagram depicting the changes in the roll strength of a college in four faculties from 2001-02 to 2003-04. Study the above bar diagram and answer the questions.*

144. The percentage of students in Law faculty in 2003-04 is
(a) 18.5% (b) 15.6%
(c) 16.7% (d) 14.8%

145. Percentage of increase in Science students in 2003-04 over 2001-02 is
(a) 50% (b) 150%
(c) $66\frac{2}{3}$% (d) 75%

146. The percentage of students in Science faculty in 2001-02 is
(a) 26.9% (b) 27.8%
(c) 29.6% (d) 30.2%

Directions (Q. Nos. 147-150) *The following pie chart shows the marks scored by a student in different subjects - viz. Physics (Ph), Chemistry (Ch), Mathematics (M), Social Science (SS) and English (E) in an examination. Assuming that total marks obtained for the examination is 810, answer the questions given below.*

147. The marks obtained in English, Physics and Social Science exceed the marks obtained in Mathematics and Chemistry by
(a) 10% (b) $10\frac{1}{9}$%
(c) 11% (d) $11\frac{1}{9}$%

148. The difference of marks between Physics and Chemistry is same as that between
(a) Physics and English
(b) Mathematics and English
(c) English and Social Science
(d) Chemistry and Social Science

149. The marks obtained in Mathematics and Chemistry exceed the marks obtained in Physics and Social Science by
(a) 30 (b) 40
(c) 45 (d) 50

150. The subject in which the student obtained 135 marks is
(a) Physics (b) Chemistry
(c) Mathematics (d) English

Directions (Q. Nos. 151-155) *In these questions some parts of the sentences have errors and some are correct. Find out which part of a sentence has an error. If a sentence is free from error, blacken the oval corresponding to (d)..*

151. We have been knowing (a)/ each other (b)/ since we were children. (c)/ No error (d)

152. Neither of the teams (a)/ are sensible enough (b)/ to do this task. (c)/ No error (d)

153. If I was he (a) / I wouldn't accept (b)/ this project. (c)/ No error (d)

154. The teacher advised to (a)/ the student to borrow (b)/ a book from the library within three days. (c)/ No error (d)

155. I insisted (a)/ on his going (b)/ there immediately. (c)/ No error (d)

Directions (Q.Nos. 156-160) *In these questions sentences are given with blanks to be filled with an appropriate word(s). Four alternatives are suggested for each question. Choose the correct alternative out of the four.*

156. The Information and Communication Technology has _____ age and employs very highly paid technocrats.
(a) come of
(b) come upon
(c) come out of
(d) come through

157. They reached the railway station before the train _____ .
(a) had left (b) had been left
(c) left (d) was leaving

158. He slipped _____ his old ways and started drinking again.
(a) into (b) off (c) by (d) in

159. All is not well_____ the automobile sector.
(a) of (b) down
(c) in (d) to

160. Many premier educational institutions come forward to have a _____ with flourishing industries.
(a) tie-down (b) tie-up
(c) tie-in (d) tie-on

Directions (Q. Nos. 161-165) *In these questions out of the four alternatives, choose the one which best expresses the meaning of the given word.*

161. Stern
(a) Lenient (b) Young
(c) Stem (d) Strict

162. Citadel
(a) Metropolis (b) Mansion
(c) Fortress (d) Palace

163. Aberration
(a) Justification (b) Intensification
(c) Deviation (d) Rationality

For more materials visit www.educationobserver.com/forum

Directions (Q. Nos. 164-166) *In these questions choose the word opposite in meaning to the given word and mark it in the Answer Sheet.*

164. Dormant
(a) Active (b) Inactive
(c) Dorsal (d) Domestic

165. Tranquility
(a) Disturbance (b) Quiet
(c) Serenity (d) Peace

166. Dwindle
(a) Decrease (b) Diminish
(c) Shrink (d) Increase

Directions (Q. Nos. 167-171) *In these questions four alternatives are given for the Idiom / Phrase bold in the sentence. Choose the alternative which best expresses the meaning of the Idiom/Phrase.*

167. Acquiring a job is a cakewalk for a student who has good academic performance coupled with good attitude.
(a) walk away with a cake
(b) a difficult achievement
(c) a walkway made with cakes
(d) an easy achievement

168. Let sleeping dogs lie.
(a) Do not bring up an old controversial issue
(b) Dogs can raise tempers
(c) Do not allow dogs to stand
(d) Prevent dog mobility

169. To get admission in present day educational institutions, all children should be born with a silver spoon in the mouth.
(a) be born to silver spoon manufacturer
(b) always hold a silver spoon
(c) be born with silver spoon
(d) be born in a rich family

170. A man of straw means
(a) a worthy fellow
(b) an unreasonable person
(c) a man of no substance
(d) a very active person

171. Children complain about their parents' gifts. They should learn not to look a gift horse in the mouth.
(a) not to look at a horse's mouth
(b) not to find fault with the gifts received
(c) not to ask for more gift
(d) not to find goodness in the gifts

Directions (Q. Nos. 172-181) *In these questions a sentence/part of the sentence is bold. Below are given alternatives to the bold sentence/part of the sentence at (a), (b) and (c) which may improve the sentence. Choose the correct alternative. In case no improvement is needed, your answer is (d).*

172. If I had the money I would have bought the house.
(a) If I had had the money I would have bought the house
(b) If I have the money I would have bought the house
(c) If I have had the money I would have bought the house
(d) No improvement

173. I wish I knew what is wrong with my car.
(a) I wish I had known what is wrong with my car
(b) I wish I know what is wrong with my car
(c) I wish I knew what was wrong with my car
(d) No improvement

174. Just before he died, Amar, who is a poet, wrote this poem.
(a) Just before he died, Amar, who was a poet, wrote this poem
(b) Amar, who is a poet, wrote this poem just before he died
(c) Amar wrote this poem, who is a poet, just before he died
(d) No improvement

175. The flag will be risen on the 15th of August.
(a) The flag will be roused on the 15th of August
(b) The flag will be rising on the 15th of August
(c) The flag will be raised on the 15th of August
(d) No improvement

176. Sushma has wisdom, charm and she has a good sense of humour.
(a) Sushma had a good sense of humour
(b) a good sense of humour
(c) has a good sense of humour
(d) No improvement

177. They knocked down ten houses when they built the new road.
(a) ruptured
(b) removed
(c) pulled down
(d) No improvement

178. Don't sit in the grass. It's wet.
(a) by the side of
(b) on
(c) beside
(d) No improvement

179. The game is more important than the winning of the prize.
(a) The gaming is more important than the winning of the prize
(b) The game is more important than winning of the prize
(c) Gaming is more important than winning of the prize
(d) No improvement

180. The actor is out of jail, and not exactly a free man, since he will be under house arrest for an additional 90 days.
(a) but not exactly a free man
(b) though exactly a free man
(c) if not exactly a free man
(d) No improvement

181. Some players on the team suffer from chronic knee problems and will not play in the next playoff.
(a) Some player on the team suffered
(b) Some player on the team suffer
(c) Some players on the team suffers
(d) No improvement

Directions (Q. Nos 182-188) *In these questions out of the four alternatives, choose the one which can be substituted for the given words/sentence.*

182. To reduce to nothing
(a) Cull (b) Lull
(c) Null (d) Annul

183. An obviously true or hackneyed statement
(a) Truism (b) Syllogism
(c) Iconic (d) Imagism

184. Words inscribed on a tomb
(a) Epilogue (b) Epitaph
(c) Epitome (d) Epistle

185. The act of producing beautiful handwriting using a brush or a special pen
(a) Hieroglyphics
(b) Calligraphy
(c) Stencilling
(d) Graphics

186. A word composed of the first letters of the words in a phrase.
(a) Acronym
(b) Abridgement
(c) Almanac
(d) Anachronism

For more materials visit www.educationobserver.com/forum

187. A person of obscure position who has gained wealth.
(a) Extravagant (b) Promiscuous
(c) Parvenu (d) Sumptuary

188. A study of sounds is known as
(a) semantics (b) stylistics
(c) linguistics (b) phonetics

Directions (Q. Nos. 189-190) *In these questions, four words are given in each question, out of which only one word is correctly spelt. Find the correctly spelt word.*

189. (a) Busyness (b) Bussyness
(c) Business (d) Bussiness

190. (a) Questionnaire (b) Questionnair
(c) Questionaire (d) Questionnare

Directions (Q. Nos. 191-200) *In these questions you have a passage with 10 questions. Read the passage carefully and choose the best answer to each question out of the four.*

The postmaster first took up his duties in the village of Ulapur. Though the village was a small one, there was an indigo factory nearby and the proprietor, an Englishman, had managed to get a post office established.

Our postmaster belonged to Calcutta. He felt like a fish out of water in this remote village. His office and living-room were in a dark thatched shed, not far from a green, slimy pond, surrounded on all sides by a dense growth.

The men employed in the indigo factory had no leisure, moreover they were hardly desirable companions for decent folk. Nor is a Calcutta boy an adept in the art of associating with others. Among strangers he appears either proud or ill at ease. At any rate the postmaster had but little company, nor had he much to do.

At times he tried his hand at writing a verse or two. That the movement of the leaves and clouds of the sky were enough to fill life with joy – such were the sentiments to which he sought to give expression. But God knows that the poor fellow would have felt it as the gift of a new life, if some genie of the Arabian Nights had in one night swept away the trees, leaves and all, and replaced them with a macadamised road, hiding the clouds from view with rows of tall houses.

191. What does the idiom 'fish out of water' suggest ?
(a) In unfamiliar surroundings
(b) Can die any moment
(c) Grasping for breath
(d) Amphibious creature

192. Find a word in the passage which is the opposite of 'near'.
(a) Convenient (b) Unknown
(c) Close (d) Remote

193. Find a word in the passage which means 'the owner of a business'.
(a) Constructor (b) Businessman
(b) Entrepreneur (d) Proprietor

194. The adjective used to describe the postmaster's living-room is
(a) bright (b) dark
(c) light (d) deep

195. What does the phrase 'ill at ease' in the passage mean ?
(a) Forward
(b) Disease
(c) Comfortable
(d) Uneasy

196. What does the phrase 'little company' in the passage mean ?
(a) Bad friendship
(b) Hardly any friends
(c) Small business
(d) Business-like

197. At times, the postmaster wrote
(a) poems (b) novels
(c) short stories (d) dramas

198. The postmaster wrote on the
(a) beauty of nature
(b) beauty of himself
(c) beauty of the weather
(d) beauty of the village

199. The word 'genie' means
(a) monster (b) spirit
(c) ghost (d) soul

200. Which factory was situated near the village Ulapur ?
(a) Chemical
(b) Rubber
(c) Clothes
(d) Dyes